NAME _____ DATE _____

ADDITION WORD PROBLEMS

Verify the work done by 3 friends stated as under. One of the works is wrong make it in correct procedure.

1. There are 8 girl students in the class and 8 boy students in the class. How many students are there in the class?

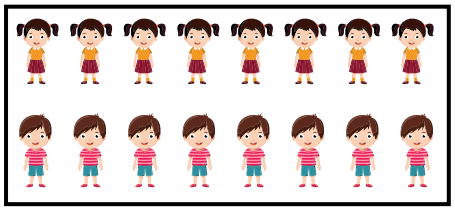

8 + 8 = 16

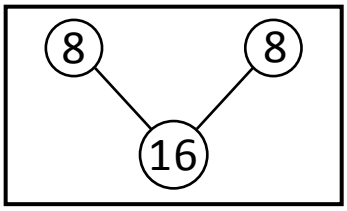

8 + 8 = 16

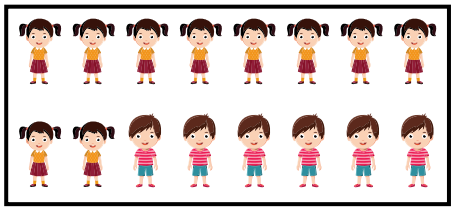

10 + 6 = 16

2. In a room there are 7 red balloons and 6 pink balloons. How many balloons are there in the room?

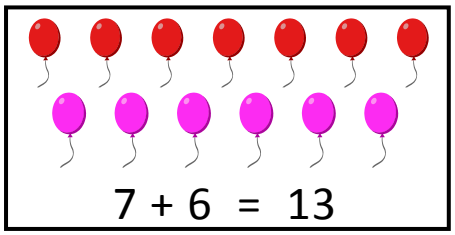

7 + 6 = 13

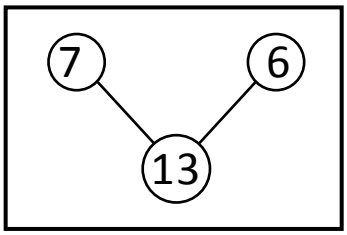

7 + 6 = 13

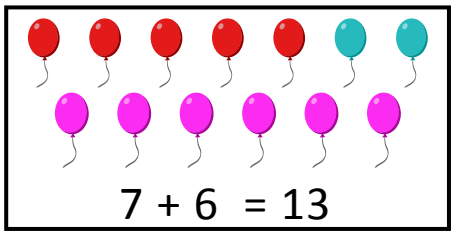

edubuzzkids.com © 2013. All Rights Reserved.